4-3 Graphing Linear Relations

Name _____

Make a t-chart for each equation, plot the points from your t-chart, and then connect the points to form a straight line on the graph below the problem.

1.

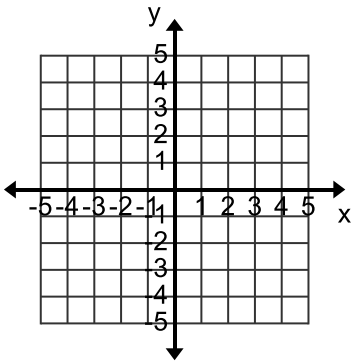

$x + y = 4$

2.

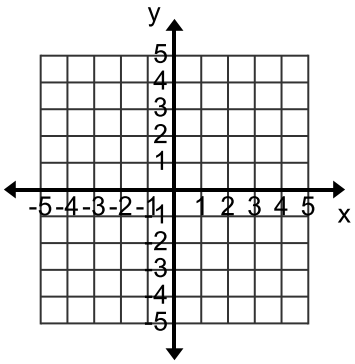

$y = 2x - 1$

3.

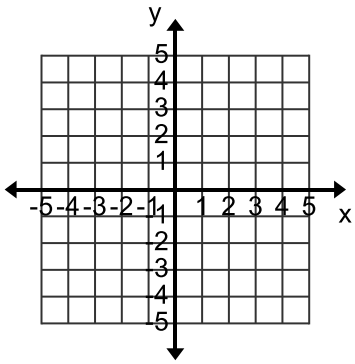

$y = x + 2$

4.

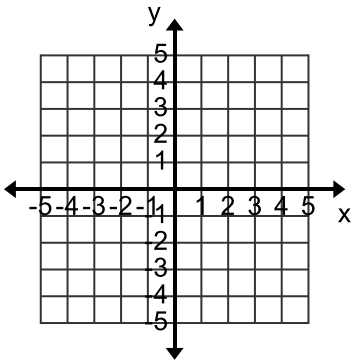

$x - y = 2$

5.

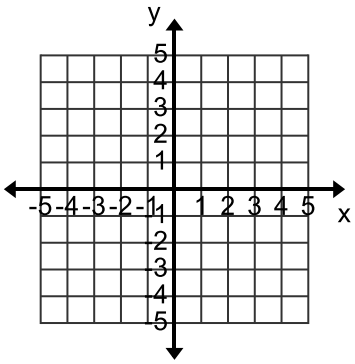

$y = 2x - 3$

6.

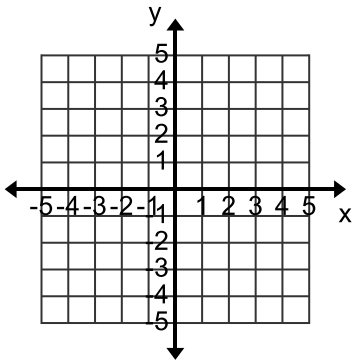

$y = 2x + 1$

7.

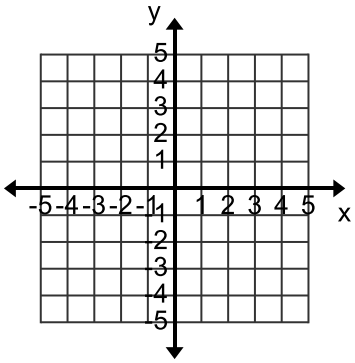

$x - y = 1$

8.

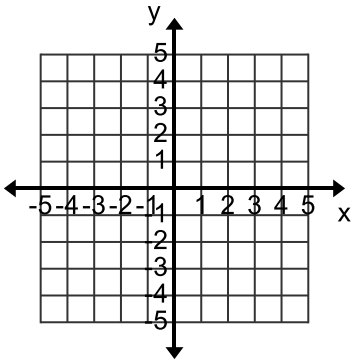

$y = x - 1$

9.

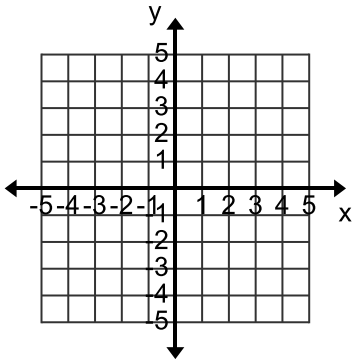

$2x + y = 7$