Trig Chapter 8 Practice Test 1

Name _____

Figure 1

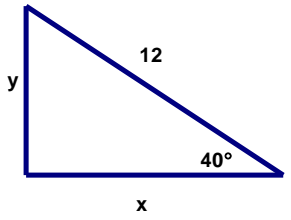

Figure 2

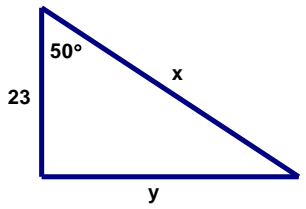

Figure 3

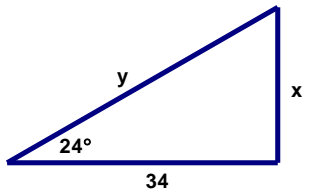

Figure 4

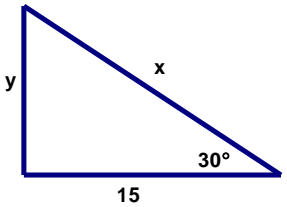

Figure 5

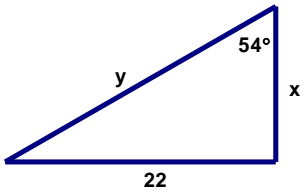

Figure 6

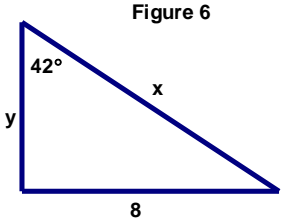

Figure 7

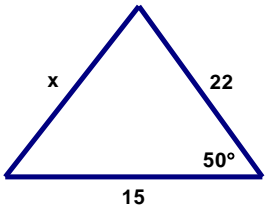

Figure 8

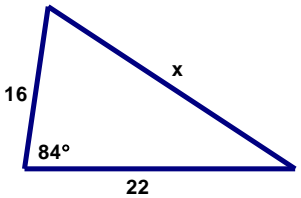

Figure 9

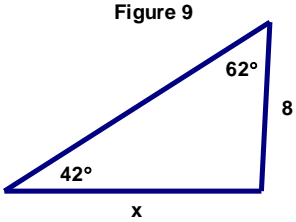

Figure 10

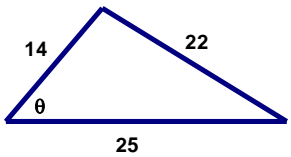

Figure 11

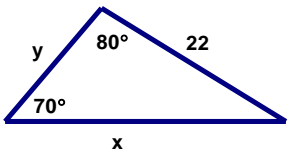

Figure 12

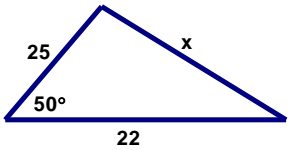

Figure 13

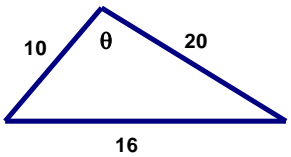

Figure 14

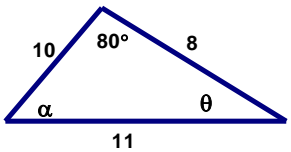

Figure 15

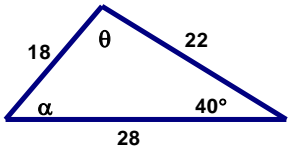

Answer Key to Figures for Chapter 8 Practice Test 1

1. In figure 1, x = _____ y = _____

2. In figure 2, x = _____ y = _____

3. In figure 3, x = _____ y = _____

4. In figure 4, x = _____ y = _____

5. In figure 5, x = _____ y = _____

6. In figure 6, x = _____ y = _____

7. In figure 7, x = _____

8. In figure 8, x = _____

9. In figure 9, x = _____

10. In figure 10, θ = _____

11. In figure 11, x = _____ y = _____

12. In figure 12, x = _____

13. In figure 13, θ = _____

14. In figure 14, θ = _____ α = _____

15. In figure 15, θ = _____ α = _____