3-4B CREDIT RECOVERY Parent Graphs

Look at the graphs below and determine the equation

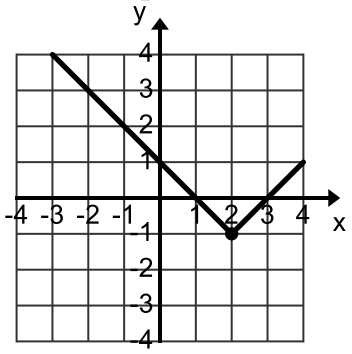

Graph 1

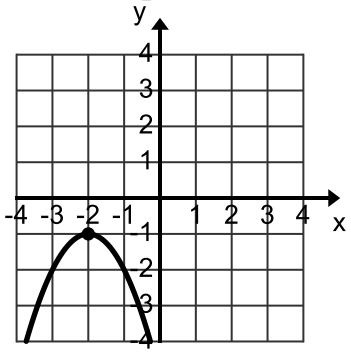

Graph 2

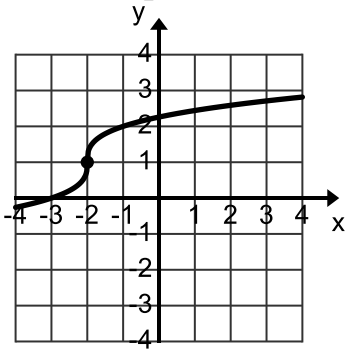

Graph 3

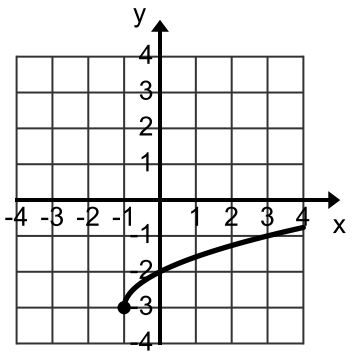

Graph 4

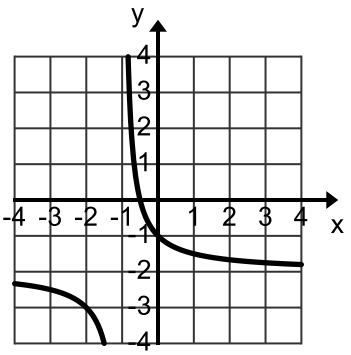

Graph 5

Graph 6

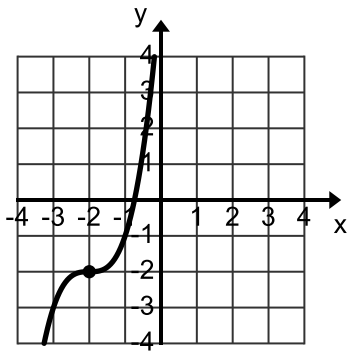

Graph 1: _____

Graph 2: _____

Graph 3: _____

Graph 4: _____

Graph 5: _____

Graph 6: _____