GRIDS 3

Name _____

	A	B	C	D	E	F	G	H
1								
2								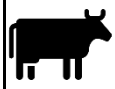
3				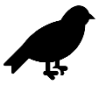				
4							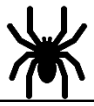	
5		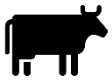						
6						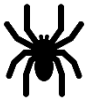		
7			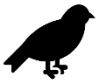					
8	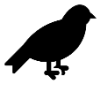						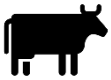	
9				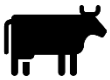				

List all the cells where the image is located.

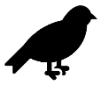 _____

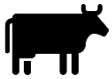 _____

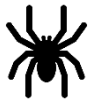 _____

Count the number of cells in which each image occurred and put that number below.

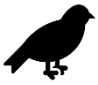 _____

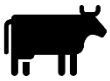 _____

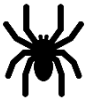 _____

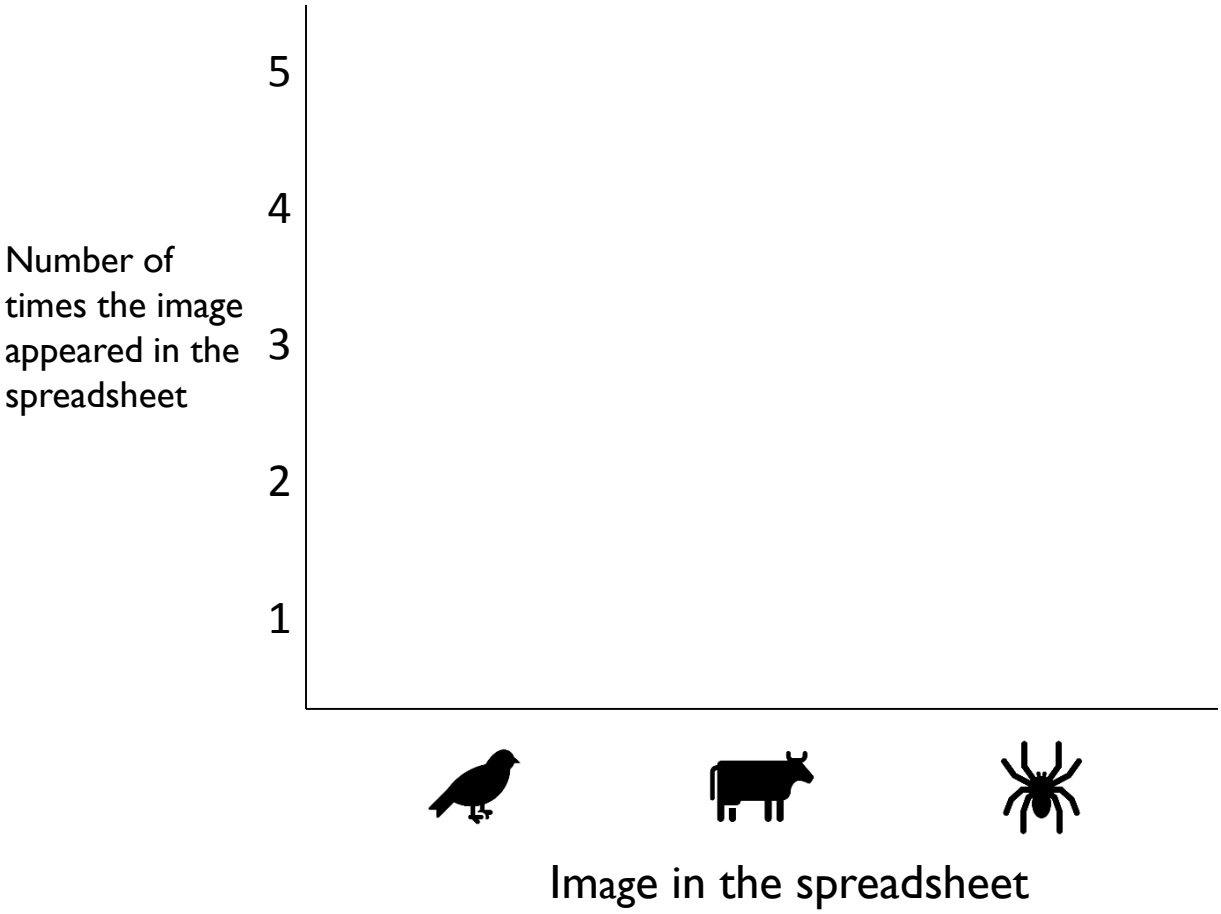

Make a bar graph below representing the data you recorded above.