# GRIDS

Name _____

| | A | B | C | D | E | F | G | H |
|---|---|---|---|---|---|---|---|---|
| 1 | | | | | | | | |
| 2 | | | | | | | | |
| 3 | | | | | | | | |
| 4 | | | | | | | | |
| 5 | | | | | | | | |
| 6 | | | | | | | | |
| 7 | | | | | | | | |
| 8 | | | | | | | | |
| 9 | | | | | | | | |

**In which cell on the grid above are the following located?**

_____ _____ _____ _____

**In which cell on the grid above is there an image that is different than all the others and why does it not belong?**

_____

_____